AQA

Please write clearly in block capitals.

Centre number | | | | | | Candidate number | | | | |

Surname _____

Forename(s) _____

Candidate signature _____

A-level
CHEMISTRY

Paper 3

Wednesday 20 June 2018 Morning Time allowed: 2 hours

Materials

For this paper you must have:
- the Periodic Table/Data Booklet, provided as an insert (enclosed)
- a ruler with millimetre measurements
- a scientific calculator, which you are expected to use where appropriate.

Instructions
- Use black ink or black ball-point pen.
- Fill in the boxes at the top of the page.
- Answer **all** questions.
- You must answer the questions in the spaces provided. Do **not** write outside the box around each page or on blank pages.
- All working must be shown.
- Do all rough work in this book. Cross through any work you do not want to be marked.

Information
- The marks for questions are shown in brackets.
- The maximum mark for this paper is 90.

Advice
- You are advised to spend about 70 minutes on **Section A** and 50 minutes on **Section B**.

For Examiner's Use	
Question	Mark
1	
2	
3	
4	
Section B	
TOTAL	

Section A

Answer **all** questions in this section.

0 1 Iodide ions are oxidised to iodine by hydrogen peroxide in acidic conditions.

$$H_2O_2(aq) + 2H^+(aq) + 2I^-(aq) \rightarrow I_2(aq) + 2H_2O(l)$$

The rate equation for this reaction can be written as

$$rate = k[H_2O_2]^a[I^-]^b[H^+]^c$$

In an experiment to determine the order with respect to $H^+(aq)$, a reaction mixture is made containing $H^+(aq)$ with a concentration of 0.500 mol dm^{-3}

A large excess of both H_2O_2 and I^- is used in this reaction mixture so that the rate equation can be simplified to

$$rate = k_1[H^+]^c$$

0 1 . 1 Explain why the use of a large excess of H_2O_2 and I^- means that the rate of reaction at a fixed temperature depends only on the concentration of $H^+(aq)$.

[2 marks]

0 1 . 2 Samples of the reaction mixture are removed at timed intervals and titrated with alkali to determine the concentration of $H^+(aq)$.

State and explain what must be done to each sample before it is titrated with alkali.

[2 marks]

0 1 . 3

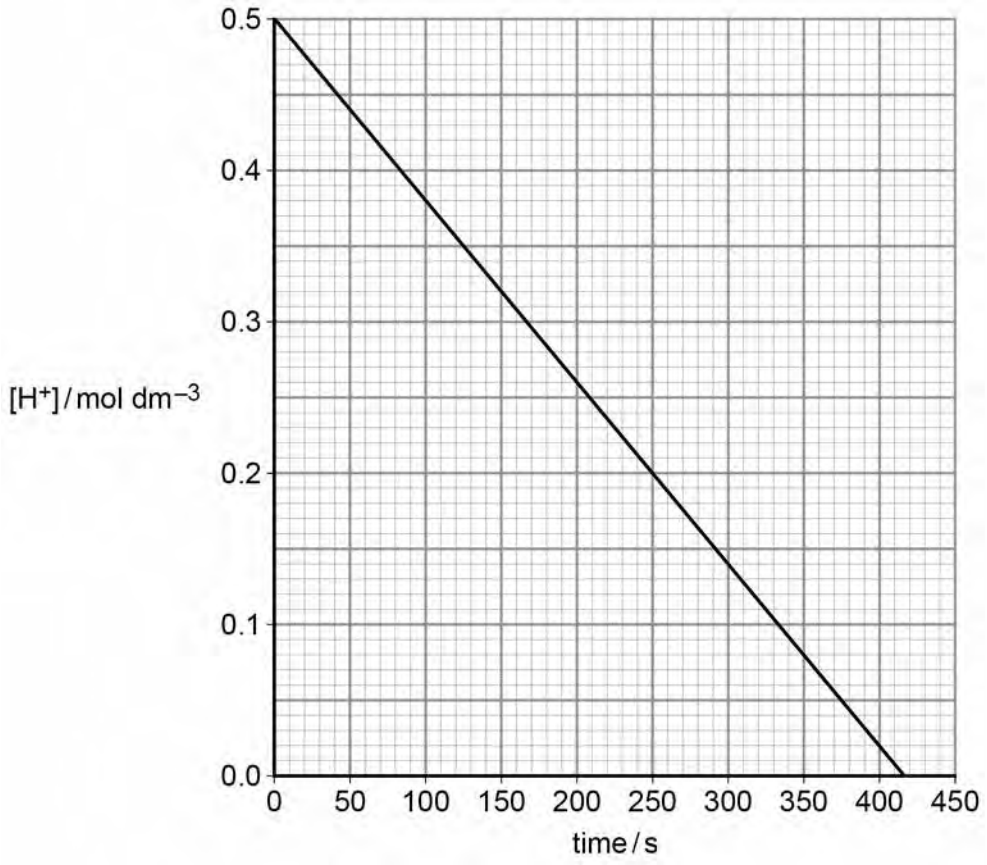

Figure 1

A graph of the results is shown in **Figure 1**.

Explain how the graph shows that the order with respect to $H^+(aq)$ is zero.

[2 marks]

_____

_____

_____

_____

0 1 . 4 Use the graph in **Figure 1** to calculate the value of k_1
Give the units of k_1

[3 marks]

k_1 _____

Units _____

0 1 . 5

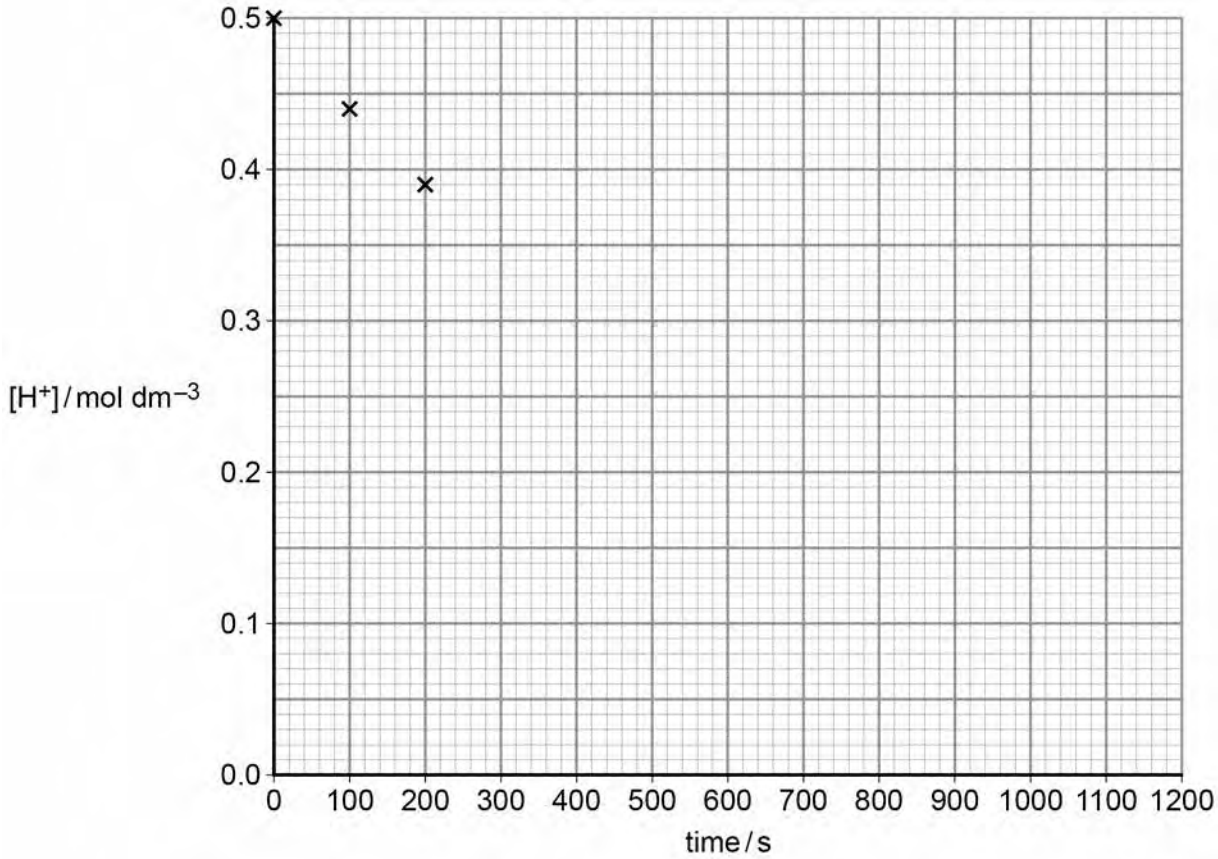

Figure 2

A second reaction mixture is made at the same temperature. The initial concentrations of $H^+(aq)$ and $I^-(aq)$ in this mixture are both 0.500 mol dm^{-3}
There is a large excess of H_2O_2

In this reaction mixture, the rate depends only on the concentration of $I^-(aq)$.

The results are shown in **Table 1**.

Table 1

Time / s	0	100	200	400	600	800	1000	1200
$[H^+]$ / mol dm^{-3}	0.50	0.44	0.39	0.31	0.24	0.19	0.15	0.12

Plot these results on the grid in **Figure 2**. The first three points have been plotted.

[1 mark]

0 1 . 6 Draw a line of best fit on the grid in **Figure 2**.

[1 mark]

0 1 . 7 Calculate the rate of reaction when $[H^+] = 0.35$ mol dm^{-3}
Show your working using a suitable construction on the graph in **Figure 2**.

[2 marks]

Rate _____ mol dm^{-3} s^{-1}

Question 1 continues on the next page

0 1 . 8 A general equation for a reaction is shown.

$$\mathbf{A}(aq) + \mathbf{B}(aq) + \mathbf{C}(aq) \rightarrow \mathbf{D}(aq) + \mathbf{E}(aq)$$

In aqueous solution, **A**, **B**, **C** and **D** are all colourless but **E** is dark blue.

A reagent (**X**) is available that reacts rapidly with **E**. This means that, if a small amount of **X** is included in the initial reaction mixture, it will react with any **E** produced until all of the **X** has been used up.

Explain, giving brief experimental details, how you could use a series of experiments to determine the order of this reaction with respect to **A**. In each experiment you should obtain a measure of the initial rate of reaction.

[6 marks]

Do not write outside the box

19

0 2 The elements sodium to sulfur in Period 3 all react with oxygen to form oxides.

0 2 . 1 Give an equation and **two** observations made for the reaction that occurs when sodium is heated in oxygen.

[2 marks]

Equation _____

Observation 1 _____

Observation 2 _____

0 2 . 2 Give an equation and **one** observation made for the reaction that occurs when phosphorus is heated in oxygen.

[2 marks]

Equation _____

Observation _____

0 2 . 3 The melting points of the highest oxides of the elements sodium to sulfur are shown in **Table 2**.

Table 2

	Highest oxide of					
	sodium	magnesium	aluminium	silicon	phosphorus	sulfur
Melting point / K	1548	3125	2345	1883	573	290

Explain the increase in melting point from sodium oxide to magnesium oxide.

[2 marks]

_____

_____

_____

_____

_____

_____

Do not write outside the box

0 2 . 4 Explain why the melting point of the oxide of silicon is much higher than that of the highest oxide of phosphorus.

[3 marks]

0 2 . 5 A sample of the highest oxide of phosphorus was prepared in a laboratory.

Describe a method for determining the melting point of the sample.
State how the result obtained could be used to evaluate its purity.

[3 marks]

12

0 3

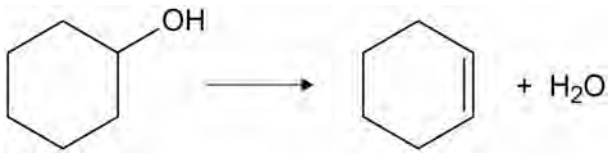

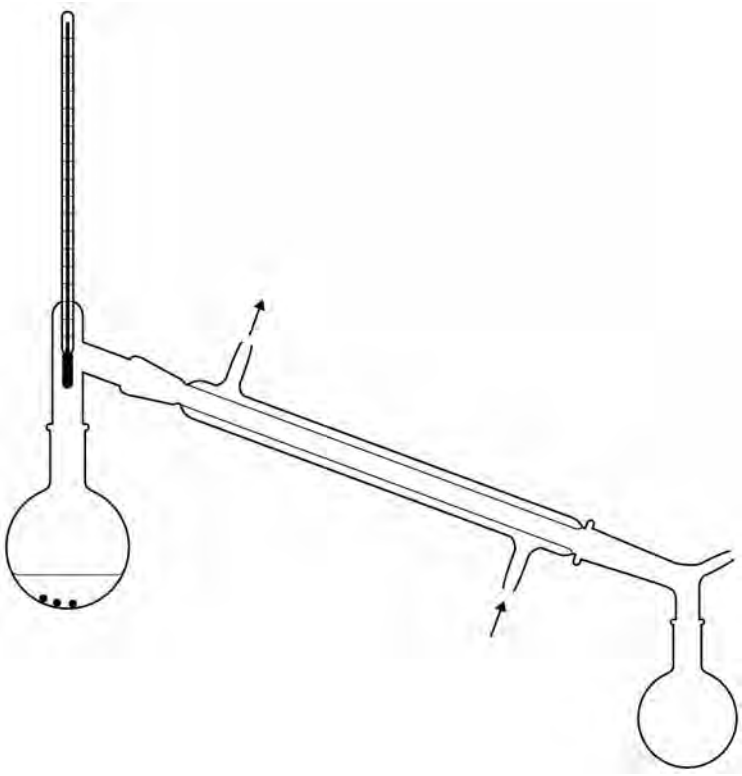

Figure 3

Cyclohexene (boiling point = 83 °C) can be prepared by the dehydration of cyclohexanol (boiling point = 161 °C) using concentrated phosphoric acid.

A student prepared cyclohexene by placing 10 cm^3 of cyclohexanol (density = 0.96 g cm^{-3}) into a round-bottomed flask.
3 cm^3 of concentrated phosphoric acid were then carefully added to the flask.
The student added a few anti-bumping granules and set up the apparatus shown in **Figure 3**.

- The student heated the mixture and collected the liquid that distilled at temperatures below 100 °C
- The distillate was poured into a separating funnel and washed by shaking with sodium carbonate solution.
- Periodically, the separating funnel was inverted and the tap opened.
- The aqueous layer was discarded and the final organic product was dried using anhydrous calcium chloride.
- After the product was dried, the drying agent was removed by filtration under reduced pressure.

0 3 . 1 The student collected 5.97 g of cyclohexene in the experiment.

Calculate the percentage yield of cyclohexene.

[3 marks]

Percentage yield _____ %

0 3 . 2 Describe a test-tube reaction, on the product, to show that the cyclohexanol had been dehydrated.
State what you would observe.

[2 marks]

_____

_____

_____

0 3 . 3 Suggest why sodium carbonate solution was used to wash the distillate.

[1 mark]

_____

_____

_____

0 3 . 4 Explain why it is important to open the tap of the separating funnel periodically.

[1 mark]

_____

_____

_____

Question 3 continues on the next page

0 3 . 5 Give a property of anhydrous calcium chloride, other than its ability to absorb water, that makes it suitable as a drying agent in this preparation.

[1 mark]

_____

_____

_____

0 3 . 6 Describe the apparatus used to remove the drying agent by filtration under reduced pressure. Your description of the apparatus can be either a labelled diagram **or** a description in words.

[2 marks]

Do not write outside the box

0 3 . 7 A sample of cyclohexene has been contaminated with cyclohexanol. The cyclohexene can be separated from the cyclohexanol by column chromatography. Silica gel is used as the stationary phase and hexane as the mobile phase.

Explain why cyclohexene has a shorter retention time than cyclohexanol.

[2 marks]

0 3 . 8 Explain how an infrared spectrum would confirm that the cyclohexene obtained from the chromatography column did **not** contain any cyclohexanol.

[1 mark]

13

Turn over for the next question

0 4 A student carried out an experiment to find the temperature rise for a reaction between hydrochloric acid and sodium hydroxide solution.

- The student used a measuring cylinder to place 50 cm^3 of 0.400 mol dm^{-3} hydrochloric acid into a glass beaker.
- The student recorded the temperature at one-minute intervals for three minutes.
- At the fourth minute the student added 50 cm^3 of 0.400 mol dm^{-3} sodium hydroxide solution and stirred to mix the solutions, but did not record the temperature.
- The student recorded the temperature at one-minute intervals for a further eight minutes.

The results are shown in **Table 3**.

Table 3

Time / min	0	1	2	3	4	5	6	7	8	9	10	11	12
Temperature / °C	19.8	19.8	19.8	19.8		21.4	21.7	21.6	21.5	21.4	21.3	21.2	21.1

0 4 . 1 Plot a graph of temperature against time on the grid opposite.
Use your graph to find the temperature rise, ΔT, at the fourth minute.
Show your working on the graph by drawing suitable lines of best fit.

[5 marks]

ΔT _____ °C

0 4 . 2 The uncertainty in each of the temperature readings from the thermometer used in this experiment was ±0.1° C

Calculate the percentage uncertainty in the value for the temperature rise.

[1 mark]

Percentage uncertainty _____

0 4 . 3 Suggest a change to the experiment that would minimise heat loss.

[1 mark]

_____

_____

Do not write outside the box

0 4 . 4 Suggest and explain another change to the experiment that would decrease the percentage uncertainty in the use of the same thermometer.

[2 marks]

_____

_____

_____

_____

0 4 . 5 A second student completed an experiment to determine the enthalpy of neutralisation for the reaction between ethanedioic acid solution (HOOCCOOH) and potassium hydroxide solution.

The student added 25 cm^3 of 0.80 mol dm^{-3} ethanedioic acid solution to 75 cm^3 of 0.60 mol dm^{-3} potassium hydroxide solution.
The temperature increased by 3.2 °C

Give an equation for the reaction between ethanedioic acid solution and potassium hydroxide solution.
Calculate the enthalpy change (ΔH) per mole of water formed in this reaction.
Assume that the specific heat capacity of the reaction mixture is 4.2 J K^{-1} g^{-1}
Assume that the density of the reaction mixture is 1.00 g cm^{-3}

[5 marks]

Equation _____

ΔH _____ kJ mol^{-1}

0 4 . 6 In a similar experiment to that in Question **04.5**, the enthalpy of neutralisation for the reaction between sulfuric acid and potassium hydroxide solution was found to be –57.0 kJ mol^{-1} per mole of water formed.

Suggest an explanation for the difference between this value and your answer to Question **04.5**.
(If you were unable to obtain an answer to Question **04.5** you should assume a value of –28.5 kJ mol^{-1}. This is **not** the correct answer.)

[2 marks]

_____

_____

_____

_____

_____

_____

16

Turn over for Section B

Section B

Answer **all** questions in this section.

Only **one** answer per question is allowed.
For each answer completely fill in the circle alongside the appropriate answer.

CORRECT METHOD 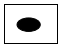

WRONG METHODS 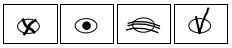

If you want to change your answer you must cross out your original answer as shown. 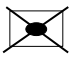

If you wish to return to an answer previously crossed out, ring the answer you now wish to select as shown. 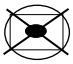

You may do your working in the blank space around each question but this will not be marked.
Do **not** use additional sheets for this working.

0 5 Which can be both an empirical and molecular formula of a stable compound?

[1 mark]

A CH_2O

B P_4O_{10}

C NH_2

D CH_3

0 6 Which diagram shows the correct bonding and correct bond polarity in a molecule of oxygen difluoride?

[1 mark]

A

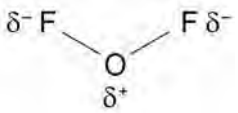

B

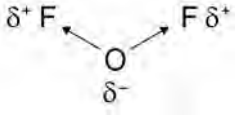

C

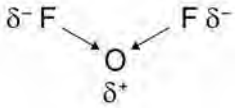

D

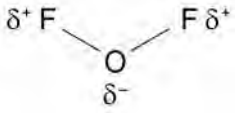

Turn over for the next question

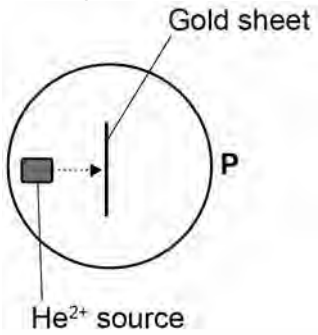

In the early twentieth century the apparatus shown in the diagram was used to investigate atomic structure. When He^{2+} particles were fired at a thin sheet of gold, most of the particles were detected at point **P**.

0 7 What conclusion can be drawn from the detection of He^{2+} particles at point **P**?

[1 mark]

A Gold atoms contain electrons. ⬭

B Gold atoms contain protons. ⬭

C Gold atoms contain neutrons. ⬭

D Gold atoms are mainly empty space. ⬭

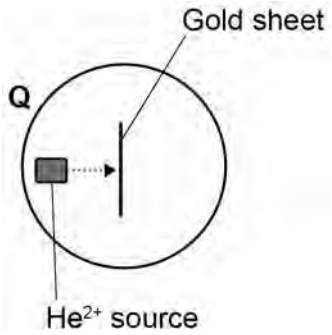

When He^{2+} particles were fired at a thin sheet of gold, about 1 in 8000 of the particles were detected at point **Q**.

0 8 What conclusion can be drawn from the detection of He^{2+} particles at point **Q**?

[1 mark]

A Gold atoms have a small, positive nucleus. ⬭

B Gold atoms have electrons in orbitals. ⬭

C Gold consists of ions in a sea of delocalised electrons. ⬭

D Gold atoms have more protons than He^{2+} particles. ⬭

0 9 Which equation represents a termination step?

[1 mark]

A $CH_3CH_2CH_3 + Br\bullet \rightarrow CH_3\overset{\bullet}{C}HCH_3 + HBr$

B $ClO\bullet + O_3 \rightarrow Cl\bullet + 2O_2$

C $RO\bullet + CH_2 = CH_2 \rightarrow ROCH_2\overset{\bullet}{C}H_2$

D $CH_3\overset{\bullet}{C}FCl + Cl\bullet \rightarrow CH_3CFCl_2$

1 0

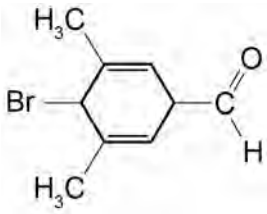

Which statement is correct about the molecule shown?

[1 mark]

A It reacts with HBr in an electrophilic substitution reaction.

B It reacts with $NaBH_4$ in a nucleophilic addition-elimination reaction.

C It reacts with ethanolic KOH in an elimination reaction.

D It reacts with KCN in a nucleophilic substitution reaction.

1 1 Which statement is correct about both 2-methylbutan-1-ol and 2-methylbutan-2-ol?

[1 mark]

A They can be formed by alkaline hydrolysis of esters.

B They can be oxidised by reaction with acidified potassium dichromate(VI).

C They can be formed by hydration of 2-methylbut-2-ene.

D They have four peaks in their ^{13}C NMR spectra.

1 2 Solutions of two compounds, **W** and **X**, react together in the presence of a soluble catalyst, **Y**, as shown in the equation

$$2\mathbf{W} + \mathbf{X} \rightarrow \mathbf{Z}$$

When the concentrations of **W**, **X** and **Y** are all doubled, the rate of reaction increases by a factor of four.

Which is a possible rate equation for this reaction?

[1 mark]

A $rate = k\,[\mathbf{W}]^2\,[\mathbf{X}]$ ⬭

B $rate = k\,[\mathbf{W}]^2\,[\mathbf{Y}]$ ⬭

C $rate = k\,[\mathbf{X}]\,[\mathbf{Y}]$ ⬭

D $rate = k\,[\mathbf{X}]\,[\mathbf{Z}]$ ⬭

1 3 A series of experiments was carried out to find the order of reaction with respect to reactant **X**. In these experiments, only the concentration of **X** was changed.

Which graph would show that the reaction is second-order with respect to **X**?

[1 mark]

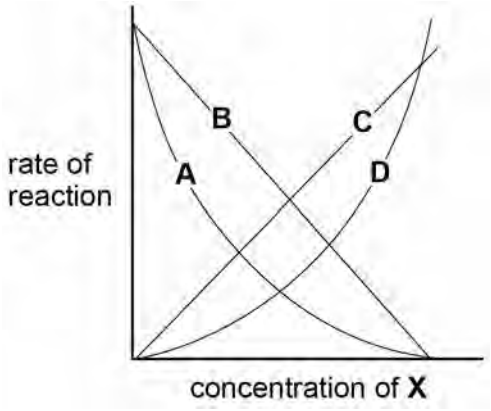

A ⬭

B ⬭

C ⬭

D ⬭

1 4 Which equation represents the process that occurs when the standard enthalpy of atomisation of iodine is measured?

[1 mark]

A $\frac{1}{2} I_2(s) \rightarrow I(g)$

B $I_2(s) \rightarrow 2I(g)$

C $\frac{1}{2} I_2(g) \rightarrow I(g)$

D $I_2(g) \rightarrow 2I(g)$

1 5 Which structure is formed by aspartic acid in solution at pH 12?

[1 mark]

A

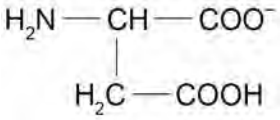

B

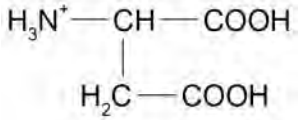

C

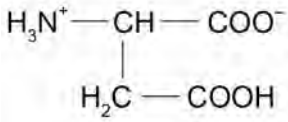

D

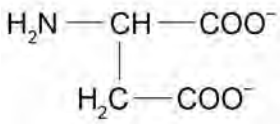

Turn over for the next question

1 6 How many peaks are there in the ^{13}C NMR spectrum of 1,4-dimethylbenzene?

[1 mark]

A 8 ⬭

B 4 ⬭

C 3 ⬭

D 2 ⬭

1 7 Which of these Period 3 elements has the highest melting point?

[1 mark]

A Aluminium ⬭

B Phosphorus ⬭

C Sodium ⬭

D Sulfur ⬭

1 8 Chlorine reacts with cold, dilute, aqueous sodium hydroxide.

Which is a complete list of the products?

[1 mark]

A Sodium chloride, sodium chlorate(I) and water ⬭

B Sodium chlorate(I) and water ⬭

C Sodium chloride, sodium chlorate(V) and water ⬭

D Sodium chloride and sodium chlorate(I) ⬭

1 9 Which products are formed when magnesium reacts with steam?

[1 mark]

A Magnesium hydroxide and hydrogen ⬭

B Magnesium hydroxide and oxygen ⬭

C Magnesium oxide and hydrogen ⬭

D Magnesium oxide and oxygen ⬭

2 0 Which observation would confirm that ammonia gas is released when solid ammonium chloride is warmed with solid calcium hydroxide?

[1 mark]

A Damp blue litmus paper turns red when touched onto the solid mixture. ⬭

B Damp red litmus paper turns blue when touched onto the solid mixture. ⬭

C Damp blue litmus paper turns red when held just above the solid mixture. ⬭

D Damp red litmus paper turns blue when held just above the solid mixture. ⬭

Turn over for the next question

2 1

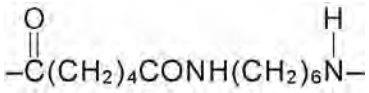

The repeating unit of a polymer is shown.

Which monomer or pair of monomers could be used to make this polymer?

[1 mark]

A $ClOC(CH_2)_4NH_2$ only

B $ClOC(CH_2)_4COCl$ only

C $ClOC(CH_2)_4COCl$ and $H_2N(CH_2)_6NH_2$

D $ClOC(CH_2)_6COCl$ and $H_2N(CH_2)_4NH_2$

2 2

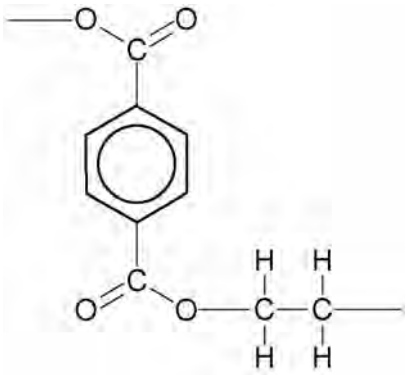

The structure of part of a polyester chain is shown.

Which statement correctly explains why plastics made from this polyester only soften at high temperatures?

[1 mark]

A Hydrogen bonds and van der Waals' forces exist between polyester chains.

B Permanent dipole-dipole forces and van der Waals' forces exist between polyester chains.

C The carbon-carbon bonds in the chain are strong.

D The carbon-oxygen bonds in the chain are strong.

2 3 The nitration of benzene uses a nitrating mixture of concentrated nitric acid and concentrated sulfuric acid.

$$HNO_3 + 2H_2SO_4 \rightarrow NO_2^+ + H_3O^+ + 2HSO_4^-$$

Which statement is correct?

[1 mark]

A HNO_3 acts as a base. ⬭

B HNO_3 acts as a catalyst. ⬭

C HNO_3 acts as an electrophile. ⬭

D HNO_3 acts as a reducing agent. ⬭

2 4 Aqueous solutions of ammonia, ethylamine and phenylamine are prepared. Each solution has the same concentration.

Which is the correct order for the pH values of these solutions?

[1 mark]

A ammonia > ethylamine > phenylamine ⬭

B ammonia > phenylamine > ethylamine ⬭

C ethylamine > ammonia > phenylamine ⬭

D ethylamine > phenylamine > ammonia ⬭

2 5 Which element forms an ionic oxide that reacts with strong alkalis?

[1 mark]

A Aluminium ⬭

B Magnesium ⬭

C Sodium ⬭

D Sulfur ⬭

2 6 Which statement is correct about this reaction?

$$[Co(NH_3)_6]^{2+} + 3H_2NCH_2CH_2NH_2 \rightarrow [Co(H_2NCH_2CH_2NH_2)_3]^{2+} + 6NH_3$$

[1 mark]

A The co-ordination number of cobalt decreases. ⬭

B The enthalpy change is large and positive. ⬭

C The entropy change is large and positive. ⬭

D The shape of the complex changes from octahedral. ⬭

2 7 Which complex exists as optical isomers?

[1 mark]

A $[Ag(NH_3)_2]^+$ ⬭

B $[Co(C_2O_4)_3]^{4-}$ ⬭

C $[Cu(EDTA)]^{2-}$ ⬭

D $[Cu(NH_3)_4(H_2O)_2]^{2+}$ ⬭

2 8 How many structural isomers with the molecular formula $C_5H_{10}O$ react with Tollens' reagent?

[1 mark]

A 3 ⬭

B 4 ⬭

C 5 ⬭

D 6 ⬭

2 9 Which ion **cannot** catalyse the reaction between iodide (I^-) and peroxodisulfate ($S_2O_8^{2-}$)?

Use the data below to help you answer this question.

[1 mark]

Half-equation	$E^{\ominus}$ / V
$S_2O_8^{2-} + 2e^- \rightarrow 2SO_4^{2-}$	+2.01
$Co^{3+} + e^- \rightarrow Co^{2+}$	+1.82
$Fe^{3+} + e^- \rightarrow Fe^{2+}$	+0.77
$I_2 + 2e^- \rightarrow 2I^-$	+0.54
$Cr^{3+} + e^- \rightarrow Cr^{2+}$	–0.41

A Co^{2+} ⬭

B Cr^{2+} ⬭

C Fe^{2+} ⬭

D Fe^{3+} ⬭

3 0 Which species has a shape that is influenced by the presence of one or more lone pairs of electrons around the central atom?

[1 mark]

A $AlCl_3$ ⬭

B ClF_3 ⬭

C IF_6^+ ⬭

D PCl_6^- ⬭

Turn over for the next question

3 1 Some 1.0 mol dm^{-3} solutions were mixed using equal volumes of each solution.

Which pair of solutions would give the greatest mass of solid?

[1 mark]

A $Ba(OH)_2$ and $MgCl_2$

B $Ba(OH)_2$ and $MgSO_4$

C $Ba(OH)_2$ and NaCl

D $Ba(OH)_2$ and Na_2SO_4

3 2 Which indicator should be used in a titration to find the concentration of a solution of methylamine using 0.010 mol dm^{-3} hydrochloric acid?

[1 mark]

A Thymol blue (pH range 1.2–2.8)

B Bromophenol blue (pH range 3.0–4.6)

C Phenol red (pH range 6.8–8.4)

D Phenolphthalein (pH range 8.3–10.0)

3 3 Lattice enthalpy values can be obtained from Born–Haber cycles and by calculations based on a perfect ionic model.

Which compound shows the greatest percentage difference between these two values?

[1 mark]

A CsF

B CsI

C LiF

D LiI

Do not write outside the box

3 4 For this reaction at equilibrium, which combination of temperature and pressure would give the greatest equilibrium yield of products?

$$W(g) + X(g) \rightleftharpoons 2Y(g) + Z(g) \qquad \Delta H = +47 \text{ kJ mol}^{-1}$$

[1 mark]

A High pressure and high temperature ⬭

B High pressure and low temperature ⬭

C Low pressure and high temperature ⬭

D Low pressure and low temperature ⬭

30

END OF QUESTIONS

There are no questions printed on this page

DO NOT WRITE ON THIS PAGE
ANSWER IN THE SPACES PROVIDED

Copyright information

For confidentiality purposes, from the November 2015 examination series, acknowledgements of third party copyright material will be published in a separate booklet rather than including them on the examination paper or support materials. This booklet is published after each examination series and is available for free download from www.aqa.org.uk after the live examination series.

Permission to reproduce all copyright material has been applied for. In some cases, efforts to contact copyright-holders may have been unsuccessful and AQA will be happy to rectify any omissions of acknowledgements. If you have any queries please contact the Copyright Team, AQA, Stag Hill House, Guildford, GU2 7XJ.

Copyright © 2018 AQA and its licensors. All rights reserved.